As Fast As…

Can you find out how many miles per hour the following items move at.

Object		Your Answer…
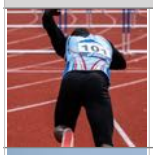	**Usain Bolt**	
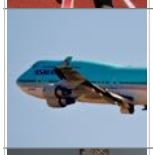	**Jumbo Jet**	
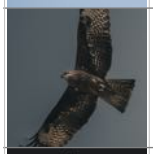	**Peregrine Falcon**	
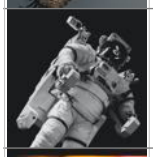	**International Space Station**	
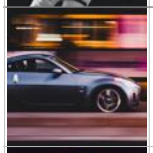	**Car on a motorway**	
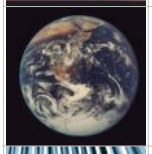	**The Earth orbiting the Sun**	
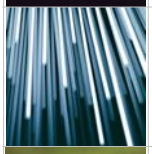	**The speed of light**	
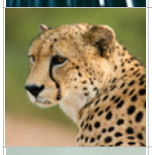	**Cheetah**	
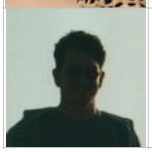	**Your time running 50 metres**	

#DSCfromHome
dundeesciencecentre.org.uk